Egypt Japan University for Science and Technology
Sustainable Architecture Program
2021-2022

E-JUST

Architecture Aptitude Test
(1 Hour)

- **All questions need to be answered by circling the appropriate answer on the question paper itself**

1- For a various types of HB pencils – H stands for
A) Heavy
B) Hard
C) Heroism
D) None of these

2-

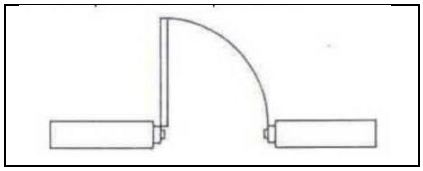

Identify the architectural symbol below:

A) Door
B) Window
C) Black Board
D) Exhibition board

3-

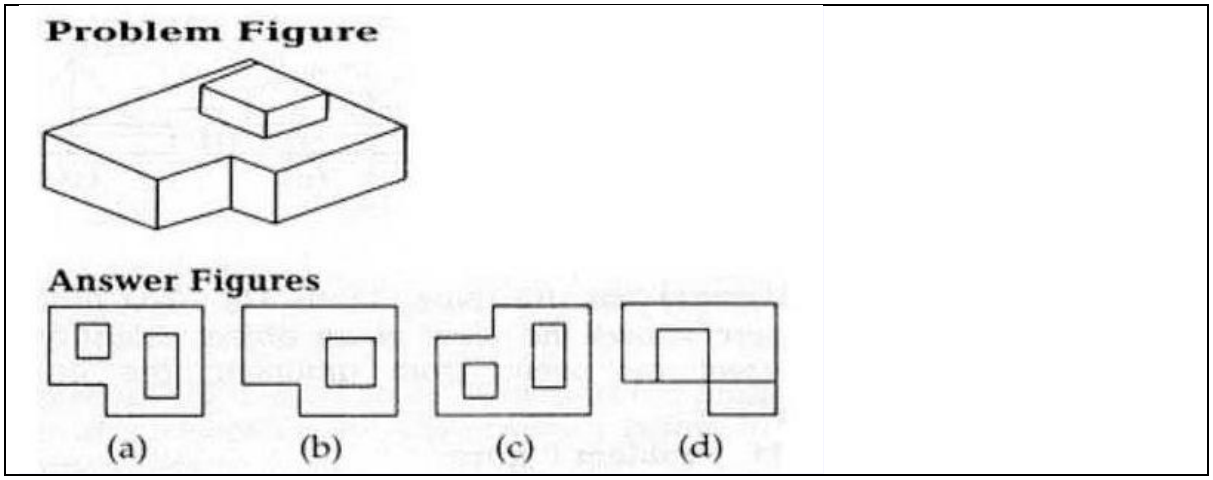

The 3D problem shows the view of an object. Identify its view among the answer figures

E-JUST

Architecture Aptitude Test
(1 Hour)

4-

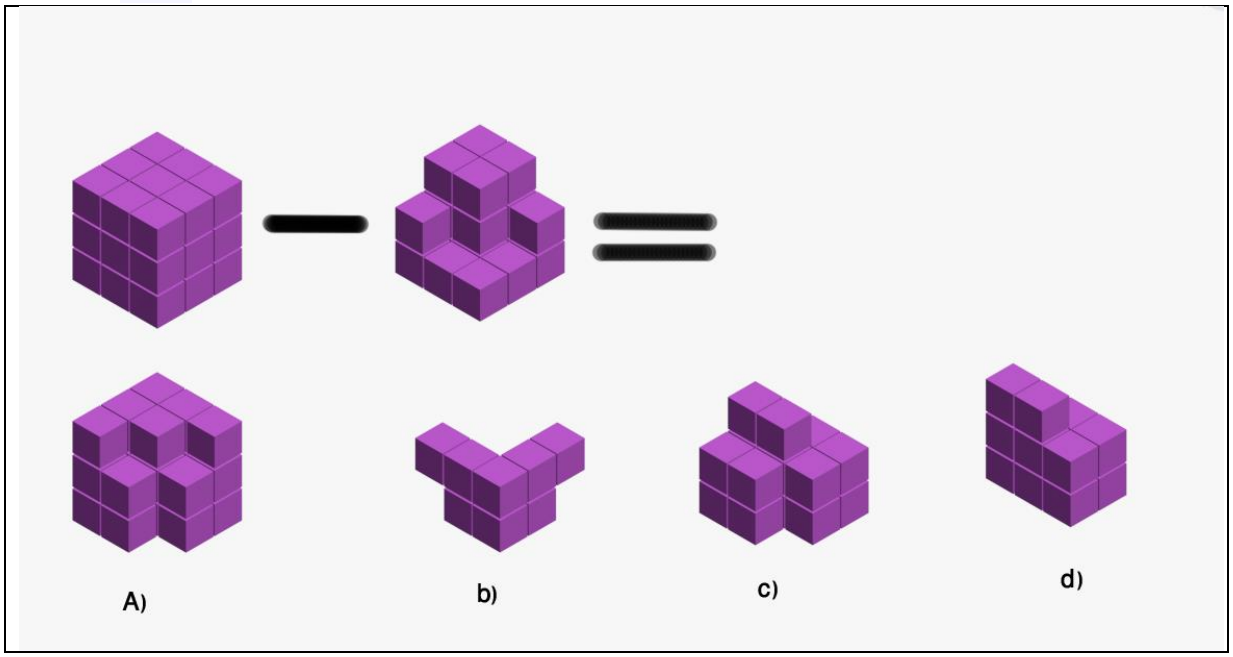

Select the correct answer & circle. There maybe more than one which exactly the same

5-

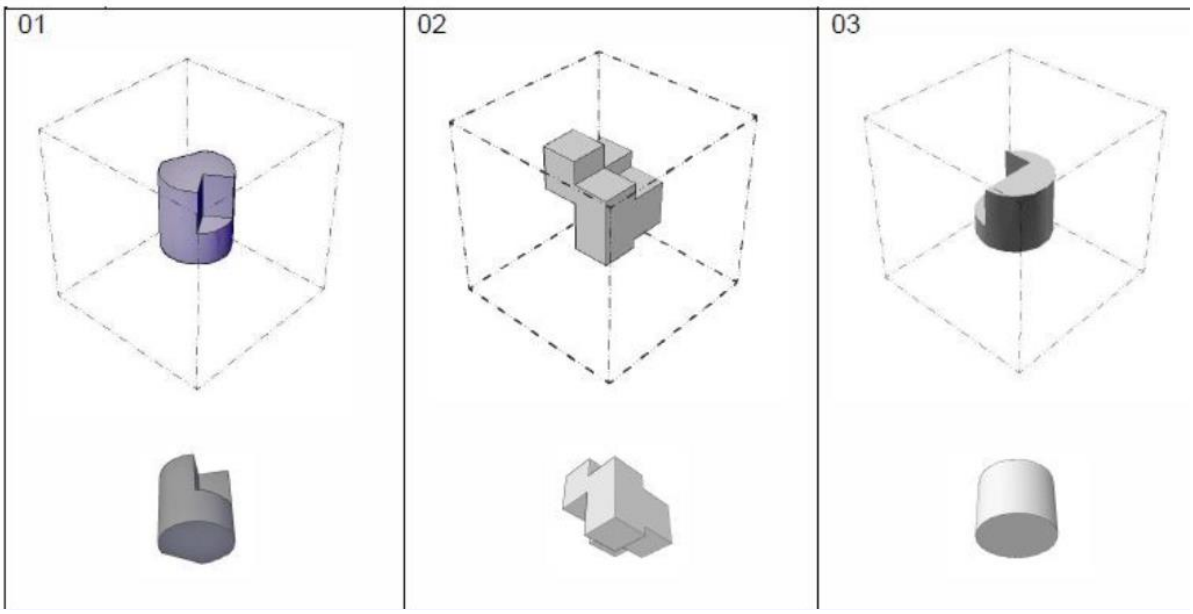

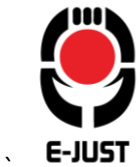

the images below show an object **floating in the middle of a glass box**. Below it, is picture of the object, in a new viewing position. You are to:

a. look at the picture of the object taken from the new position.
b. imagine yourself moving around **the glass box**, to find the corner from which the picture was taken.
c. **<u>Circle that corner</u>**

Architecture Aptitude Test
(1 Hour)

6- Draw using a pencil only, the scene of an interior perspective for a living or bedroom.
   - you can use any type of perspectives "one or tow vanishing points".
   - Use the pencil to draw the shade and shadows of the scene

Good Luck